What happens if you ... ?

Draw your answers here

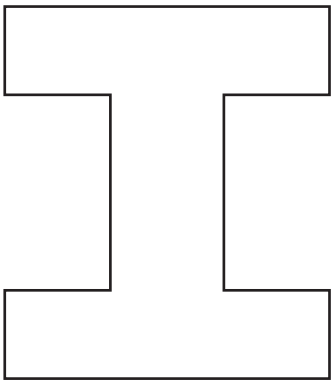

Turn the shape around by a quarter of a turn

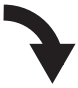

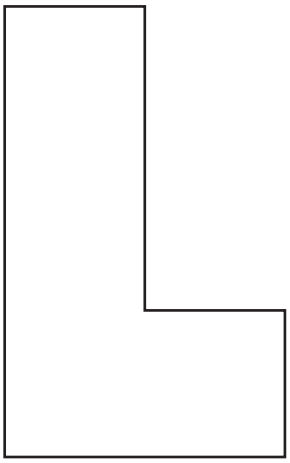

Flip the shape from top to bottom

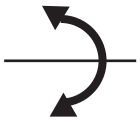

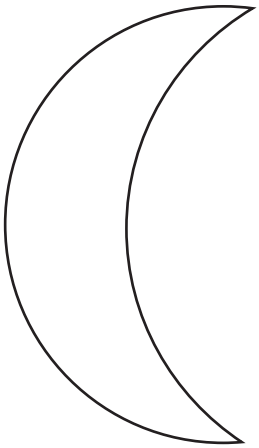

Turn the shape around by half a turn

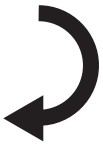

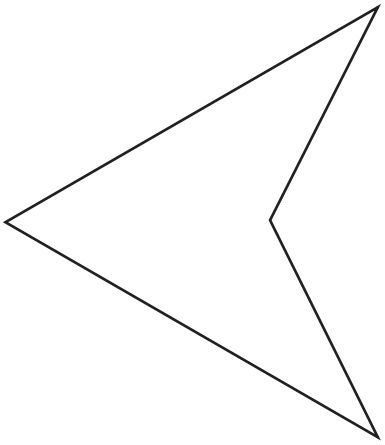

Flip the shape from left to right

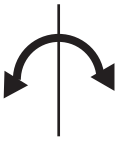

What happens if you ... ?

Draw your answers here

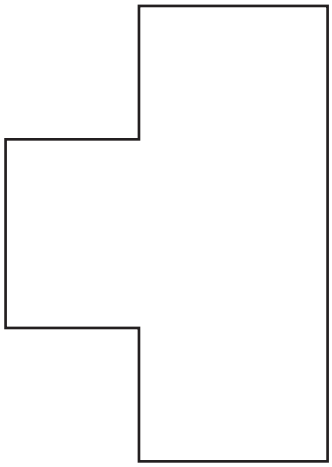

Turn the shape around by a quarter of a turn

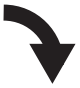

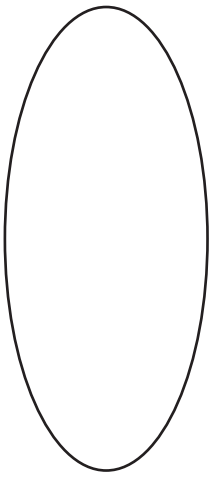

Flip the shape from left to right

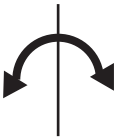

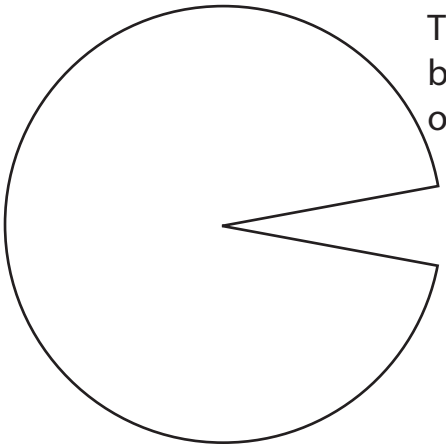

Turn the shape around by three-quarters of a turn

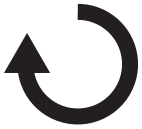

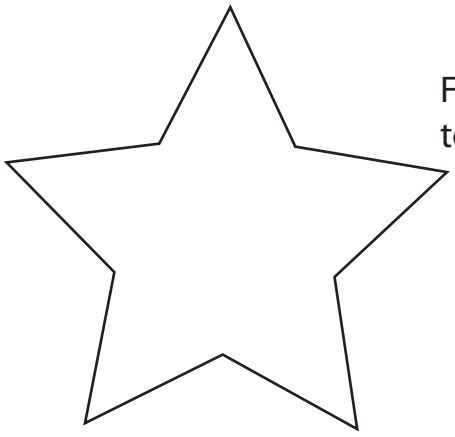

Flip the shape from top to bottom

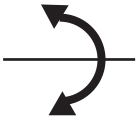

© State of Victoria, 2007