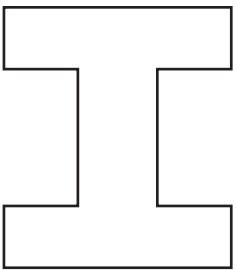

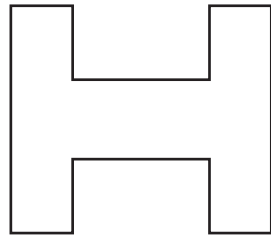
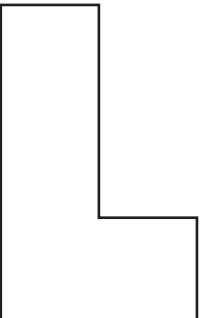

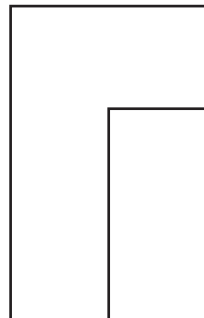
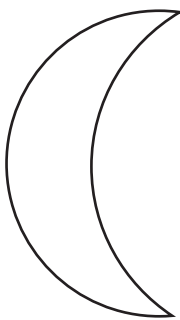




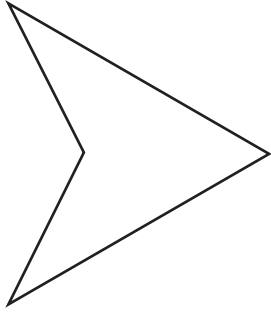


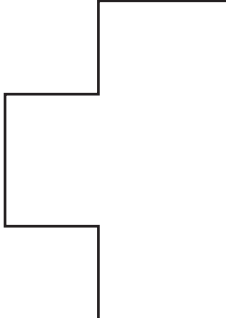

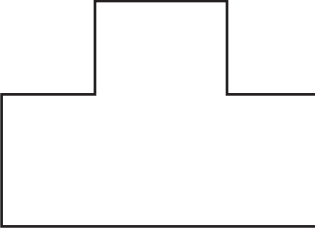



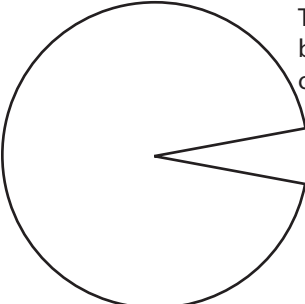

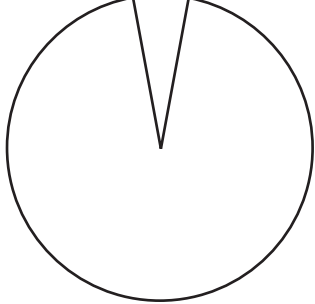

# What happens if you ... ?

Draw your answers here

 <p>Turn the shape around by a quarter of a turn</p> 	
 <p>Flip the shape from top to bottom</p> 	
 <p>Turn the shape around by half a turn</p> 	
 <p>Flip the shape from left to right</p> 	

# What happens if you ... ?

Draw your answers here

 <p>Turn the shape around by a quarter of a turn</p> 	
 <p>Flip the shape from left to right</p> 	
 <p>Turn the shape around by three-quarters of a turn</p> 	
 <p>Flip the shape from top to bottom</p> 